Count in 5s

1

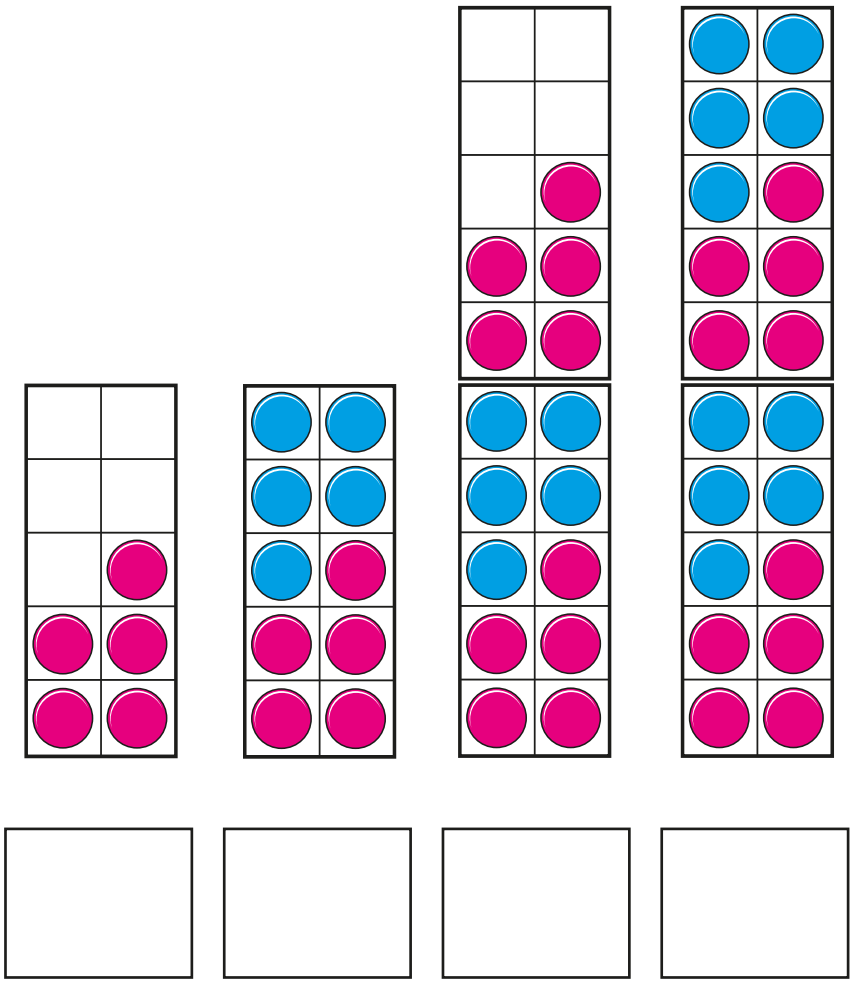

What are the numbers?

2

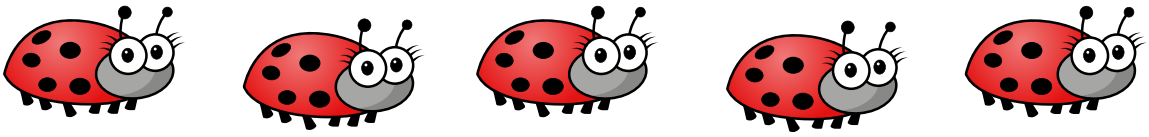

How many spots are there in total?

There are _____ spots in total.

3

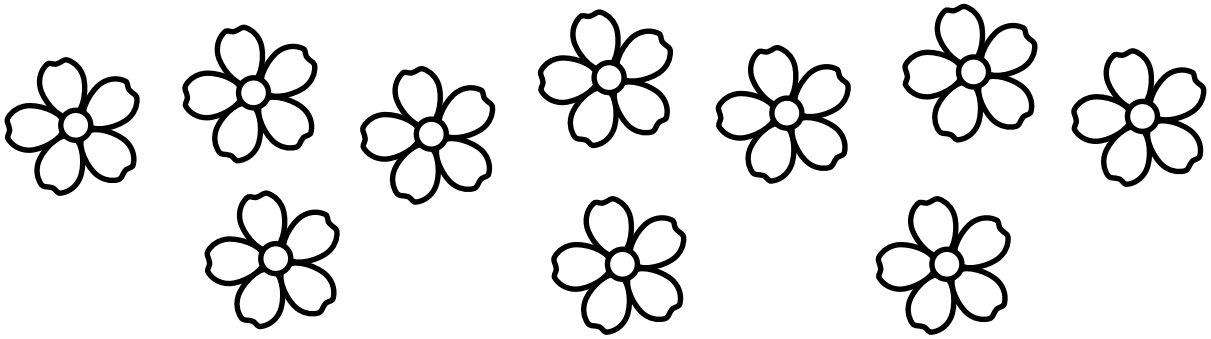

Colour 35 petals.

4 Fill in the missing numbers.

a)

0	5	10					

b)

50	45	40					

c)

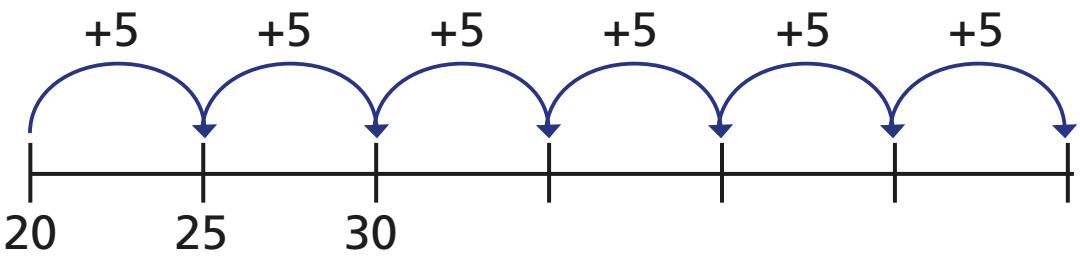

5 Mo counts up to 50 in 5s.

Eva counts up to 50 in 2s.

What numbers do they both say?

Can you spot a pattern?

© White Rose Maths 2019